Add the hours. What time is it?

It is .... o'clock.

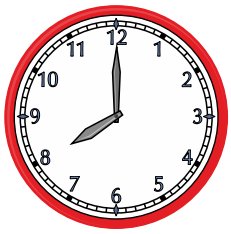

three hours later → 11:00

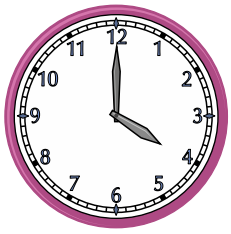

five hours later →

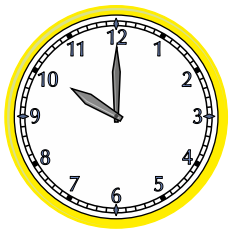

seven hours later →

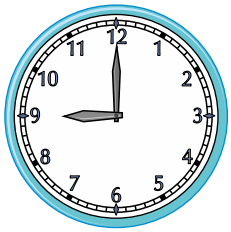

four hours later →

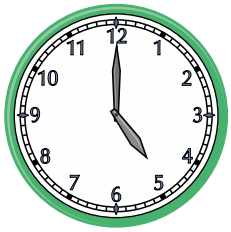

two hours later →

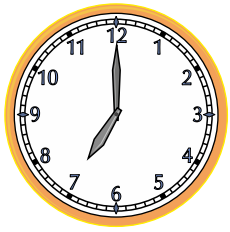

eight hours later →